5th January

$$1\frac{2}{3} - \frac{5}{6}$$

$$7\% \; of \; 600$$

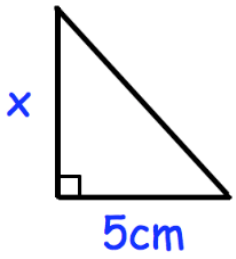

The area of the triangle is $20cm^2$

Find the height of the triangle, x

A 2p coin has a mass of 7 grams.

Find the total mass of £80 worth of 2p coins

Give your answer in kilograms

The numbers in this sequence increase by the same amount each time.

Write the missing numbers

	1	$1\frac{3}{8}$	$1\frac{3}{4}$	

© Corbettmaths 2017