Maths 11.2.21

Task: Circle the coins that would make the total. There may be more than one way to make the total.

1) 22p

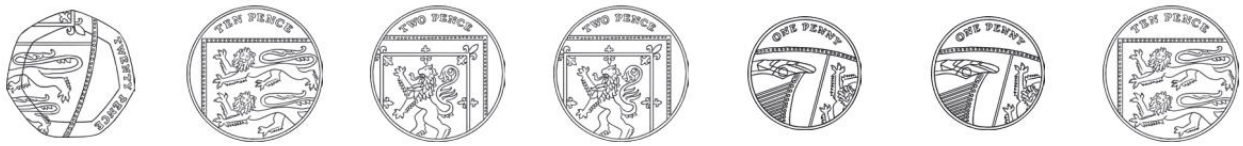

2) 40p

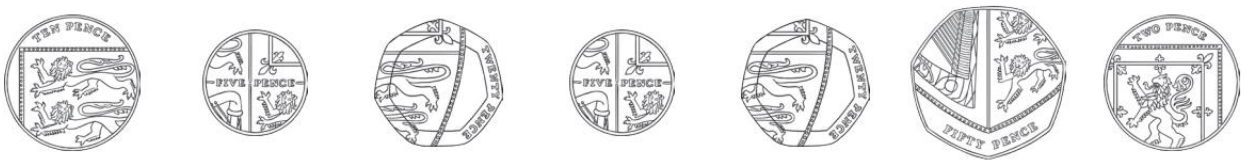

3) 56p

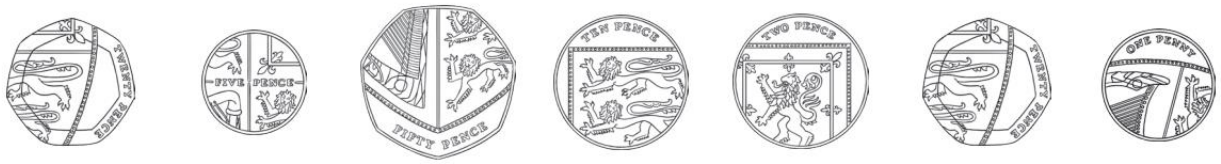

4) 81p

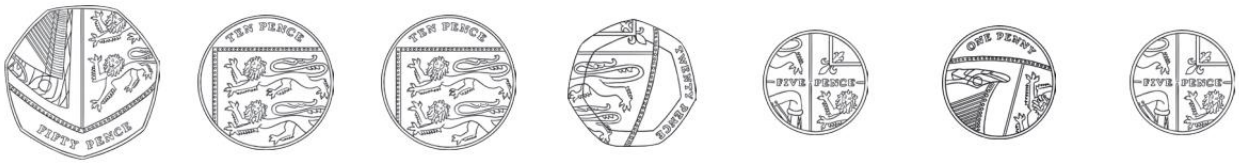

5)

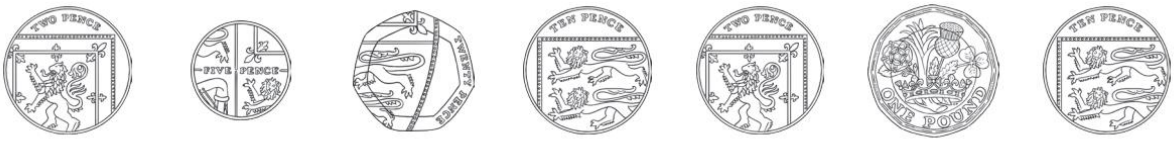

£1 and 17p

6)

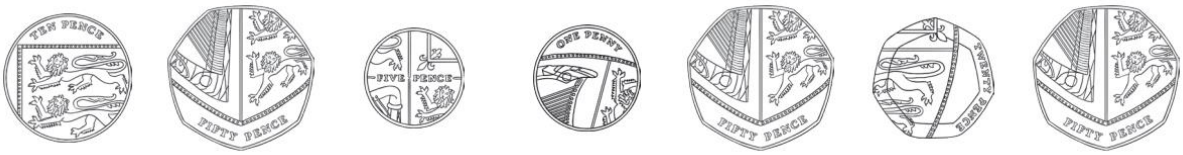

£1 and 65p

7)

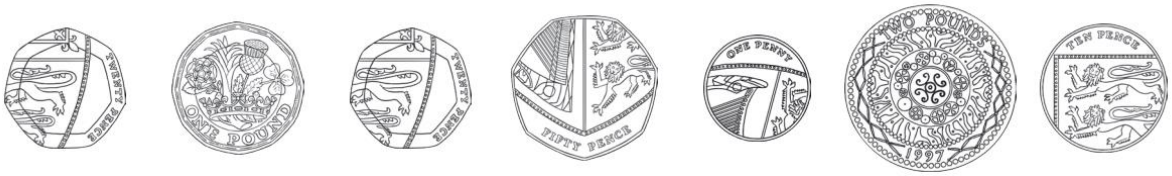

£2 and 81p